Activity Sheet: Mathematics

What is a Forest?

Instruction: Use the key below to complete the problems with these fruits found in the forest.

Key

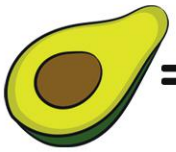 = 5 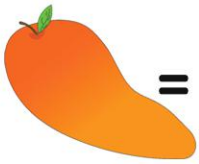 = 4 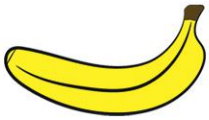 = 2 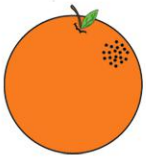 = 1

1. 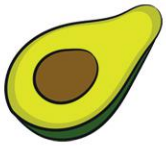 + 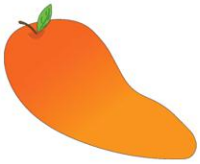 + 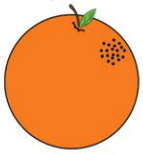 + 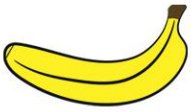 = _____

2. 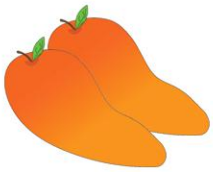 + 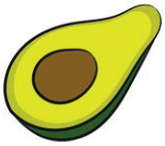 + 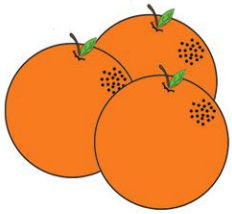 = _____

3. 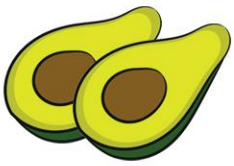 - 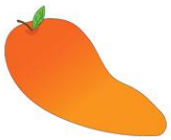 = _____

4. 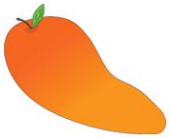 - 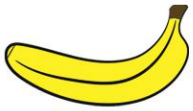 = _____